Ladybird Doubling Numbers Up To 12

twinkl

twinkl
Quality Standard
Approved

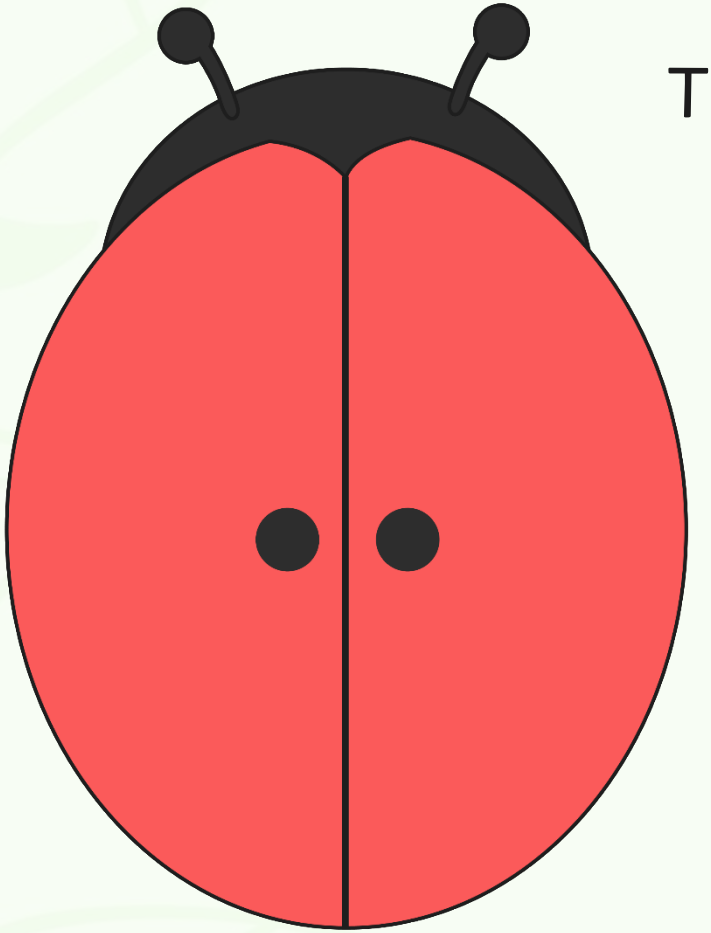

This ladybird has one spot.

What is double one?

How many spots does the ladybird have now?

1 + 1 = 2

twinkl.com

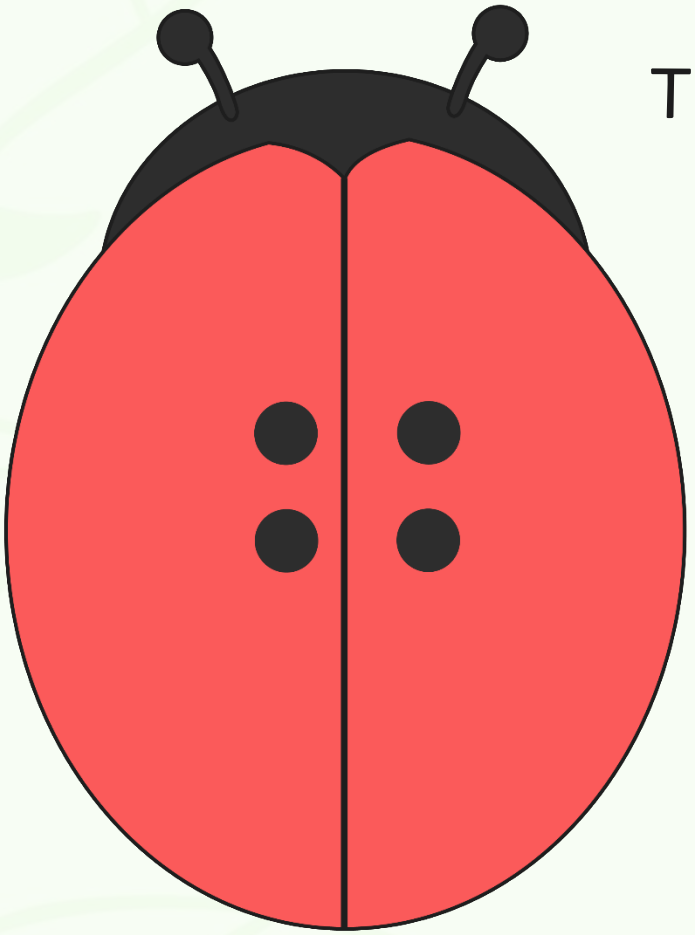

This ladybird has two spots.

What is double two?

How many spots does the ladybird have now?

$$2 + 2 = 4$$

twinkl.com

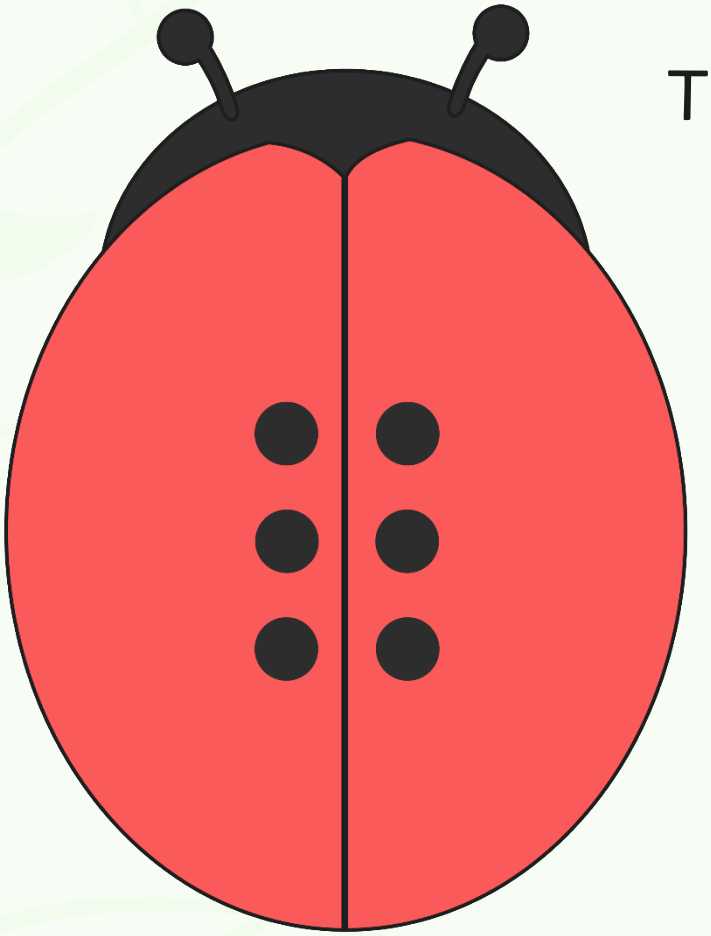

This ladybird has three spots.

What is double three?

How many spots does the ladybird have now?

3 + 3 = 6

twinkl.com

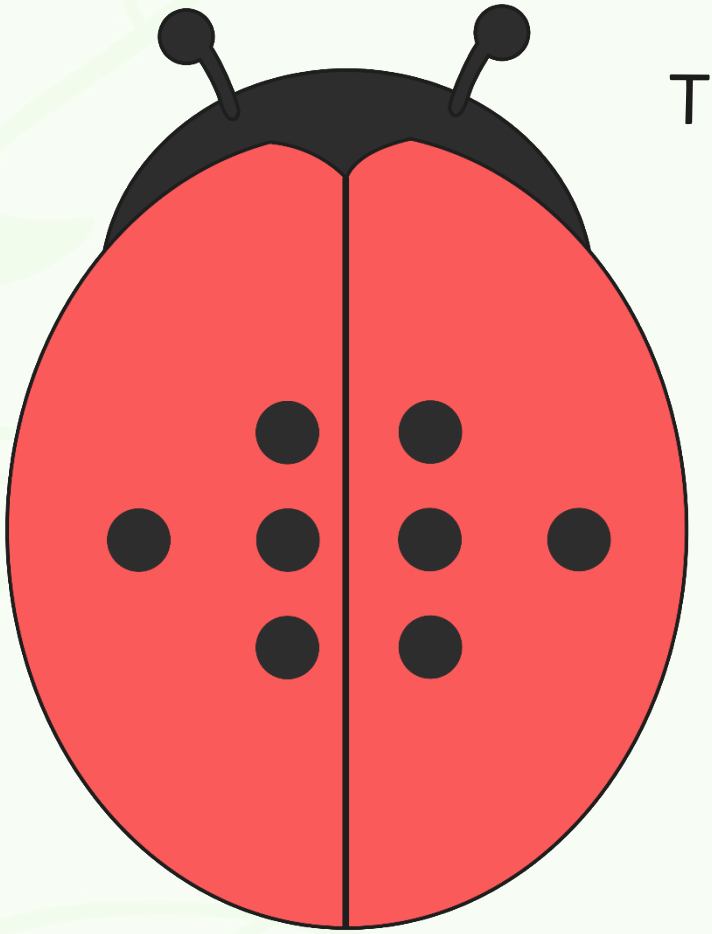

This ladybird has four spots.

What is double four?

How many spots does the ladybird have now?

$$4 + 4 = 8$$

twinkl.com

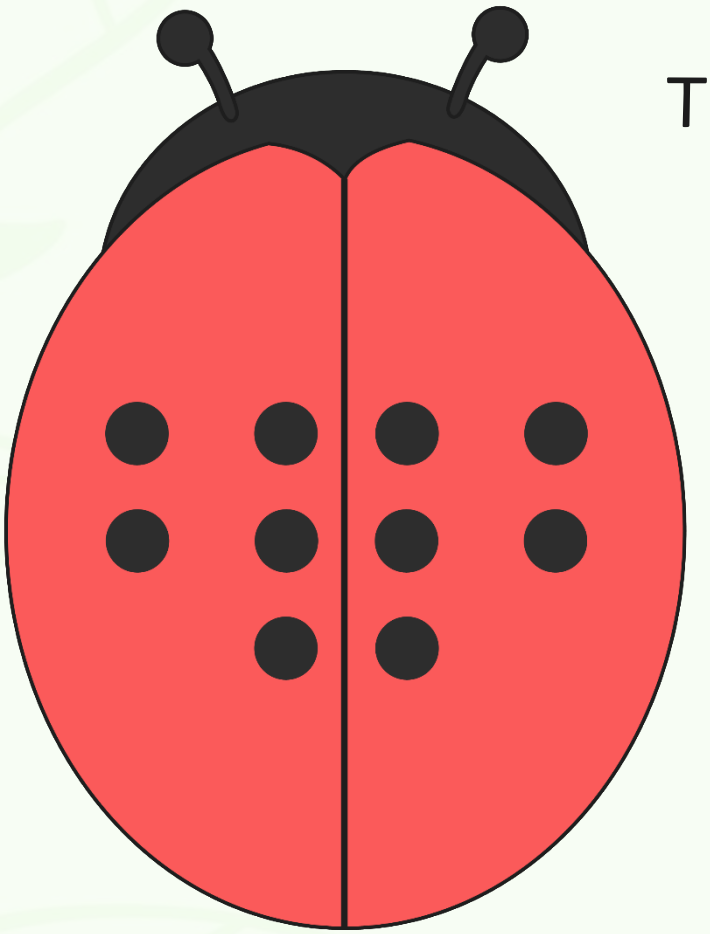

This ladybird has five spots.

What is double five?

How many spots does the ladybird have now?

5 + 5 = 10

twinkl.com

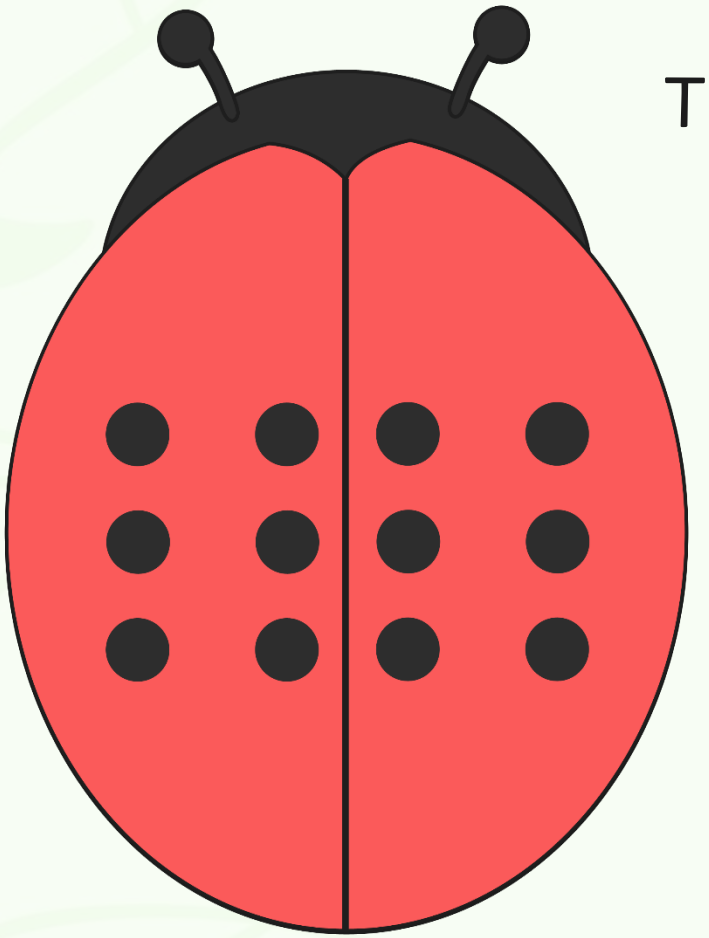

This ladybird has six spots.

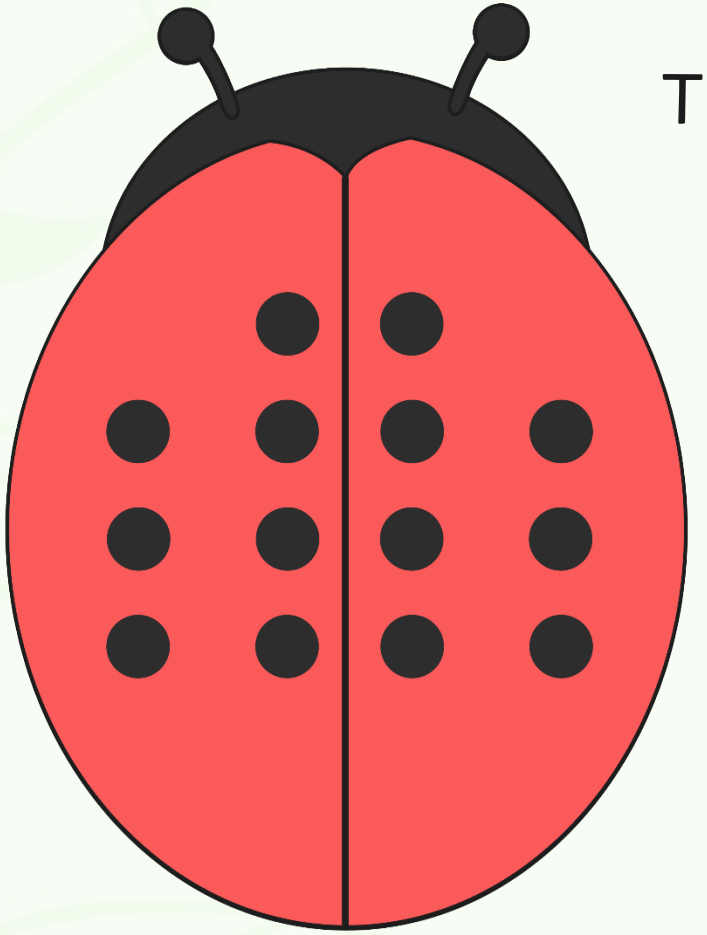

What is double six?

How many spots does the ladybird have now?

$$6 + 6 = 12$$

twinkl.com

This ladybird has seven spots.

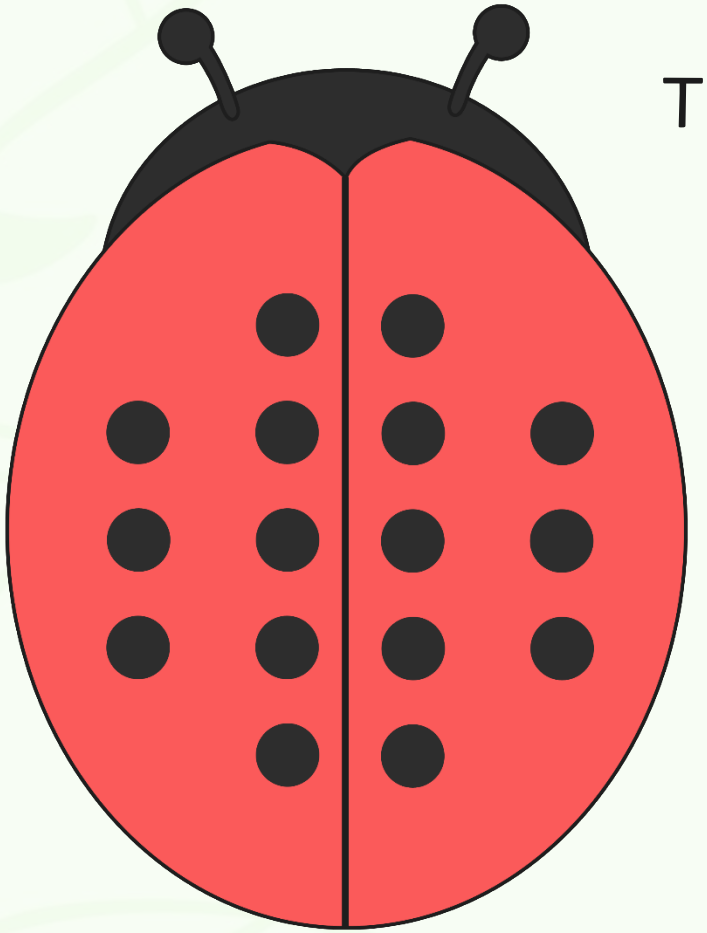

What is double seven?

How many spots does the ladybird have now?

$$7 + 7 = 14$$

twinkl.com

This ladybird has eight spots.

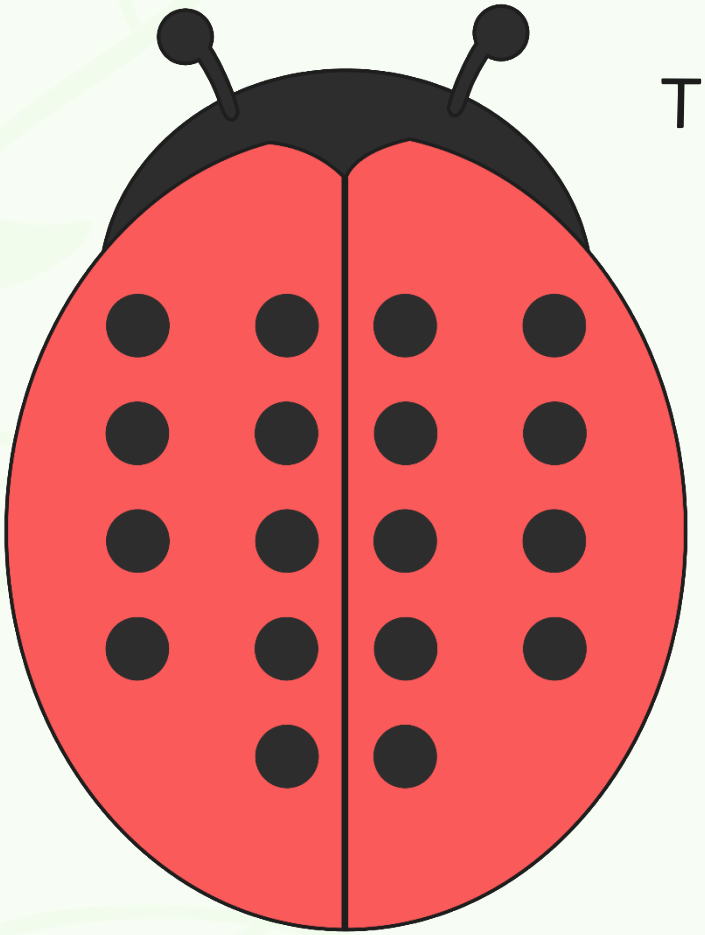

What is double eight?

How many spots does the ladybird have now?

$$8 + 8 = 16$$

twinkl.com

This ladybird has nine spots.

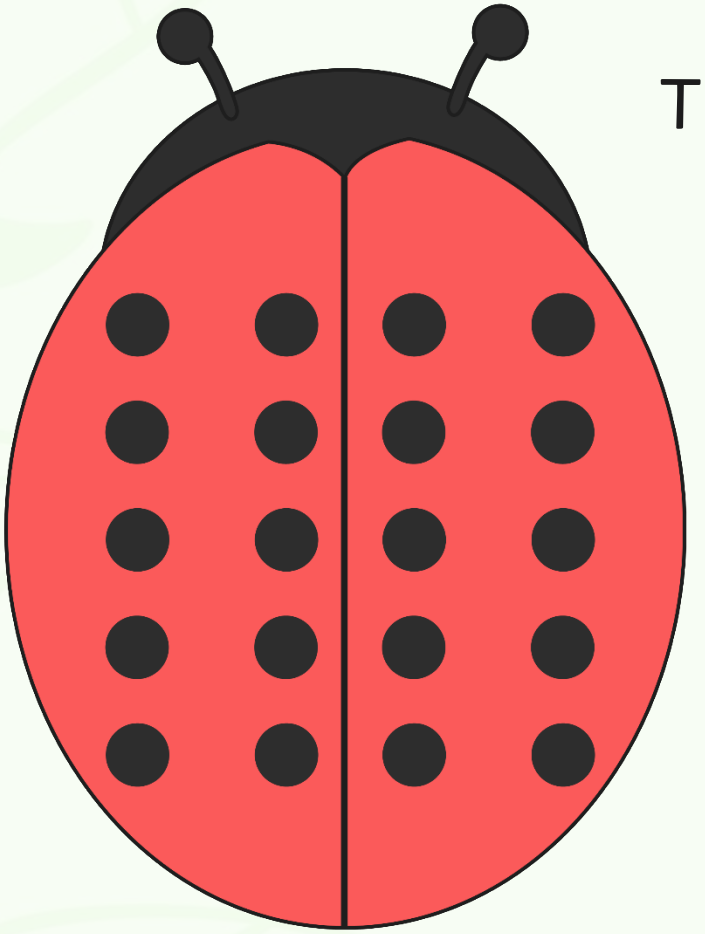

What is double nine?

How many spots does the ladybird have now?

$$9 + 9 = 18$$

twinkl.com

This ladybird has ten spots.

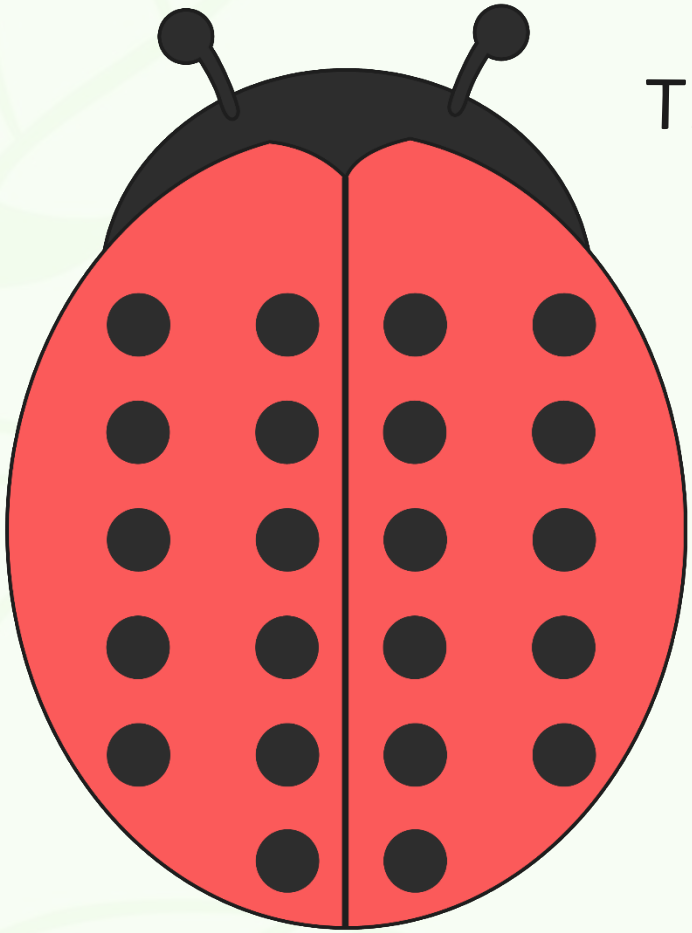

What is double ten?

How many spots does the ladybird have now?

10 + 10 = 20

twinkl.com

This ladybird has eleven spots.

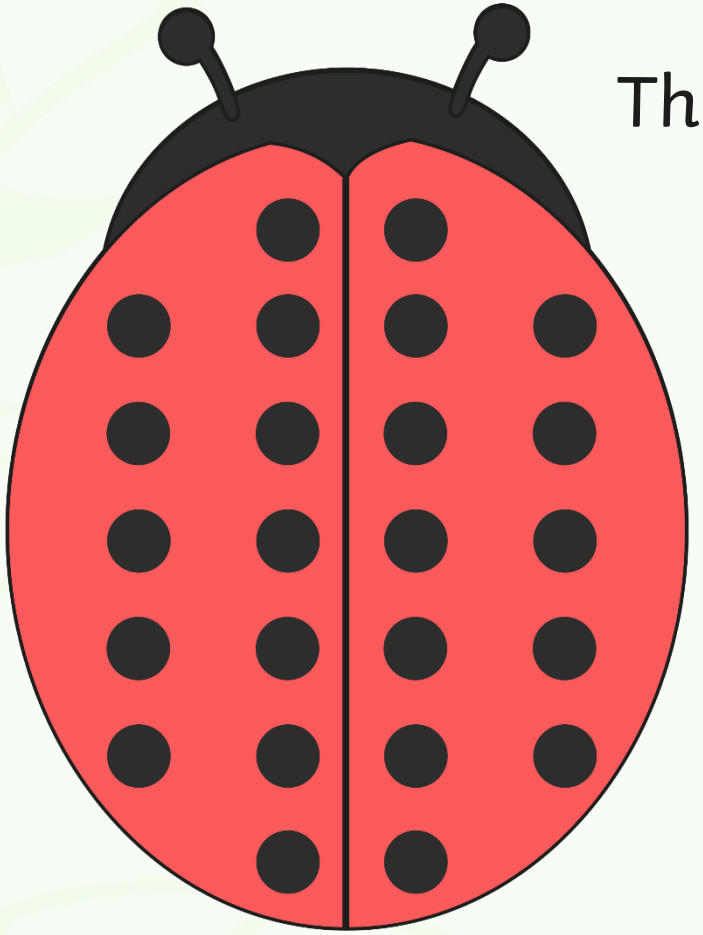

What is double eleven?

How many spots does the ladybird have now?

$$11 + 11 = 22$$

twinkl.com

This ladybird has twelve spots.

What is double twelve?

How many spots does the ladybird have now?

$$12 + 12 = 24$$

twinkl.com

twinkl

twinkl
Quality Standard
Approved