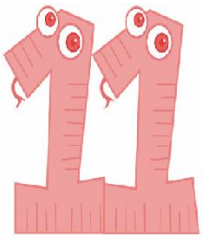

# Today is

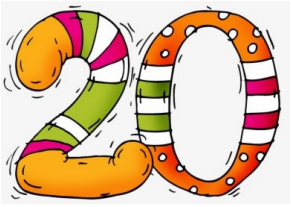

# Thursday

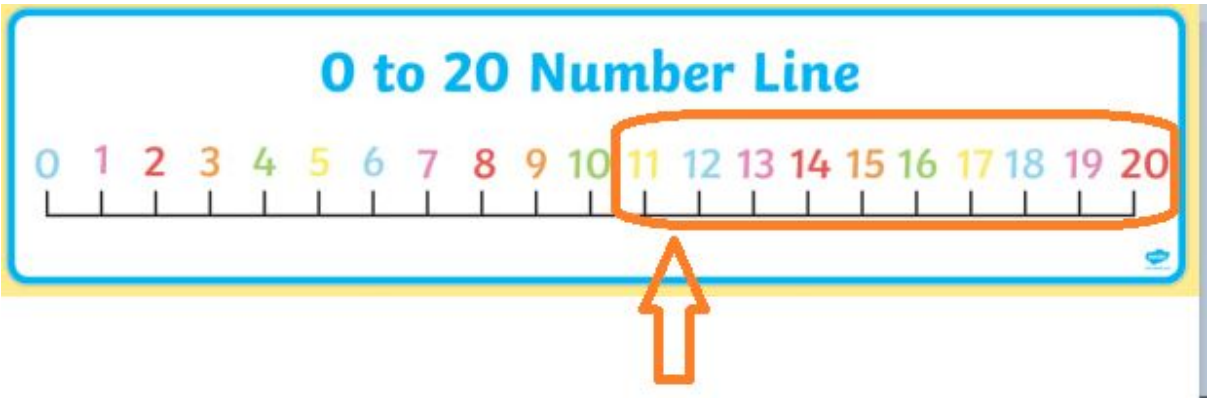

Which number is bigger?

What happens to the numbers as we go up the number line?
The numbers get **bigger.**

**Watch this video:**
[https://www.youtube.com/watch?v=E34PAOGYRNk](https://www.youtube.com/watch?v=E34PAOGYRNk)

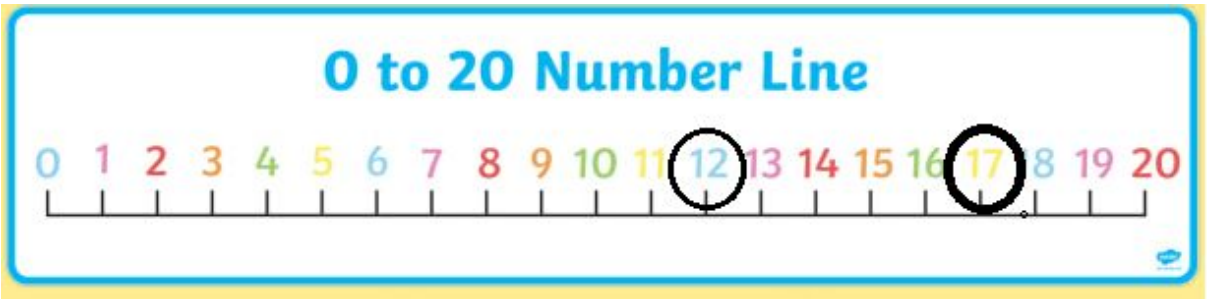

**Which is bigger 12 or 17?**

Let's draw them to help

**12** **17**

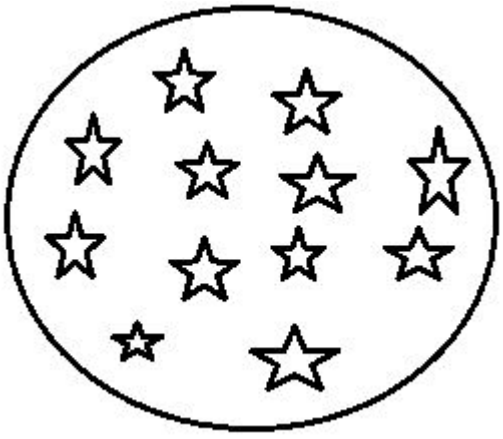

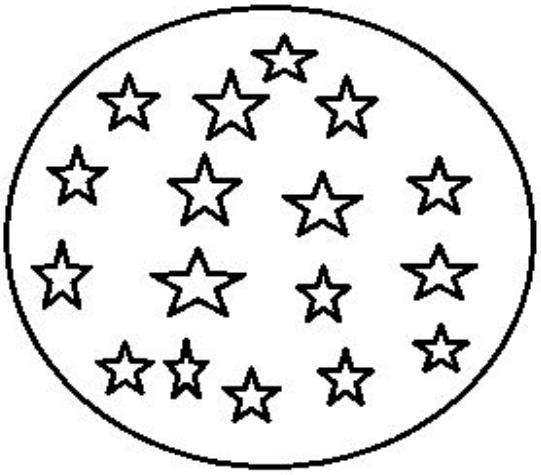

17 has **more stars**
**17 is the bigger number**

Now you try

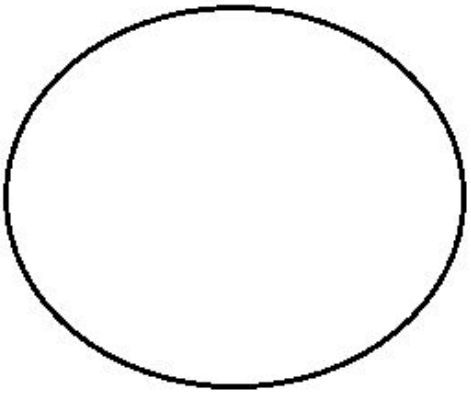

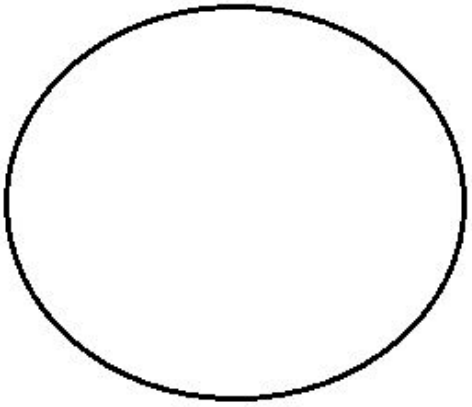

Which is bigger, 11 or 16?  Draw them and decide

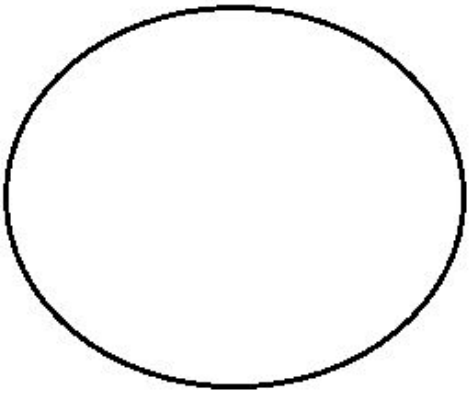

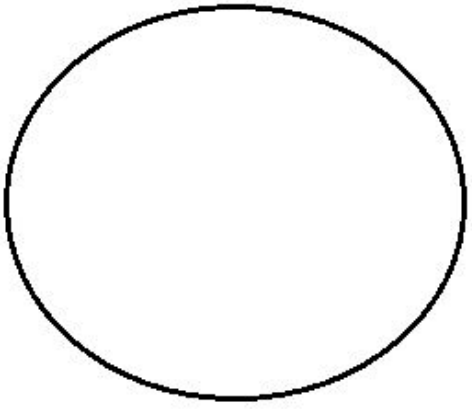

Which is bigger, 13 or 18?

Time to play a game:
https://www.topmarks.co.uk/ordering-and-sequencing/caterpillar-ordering

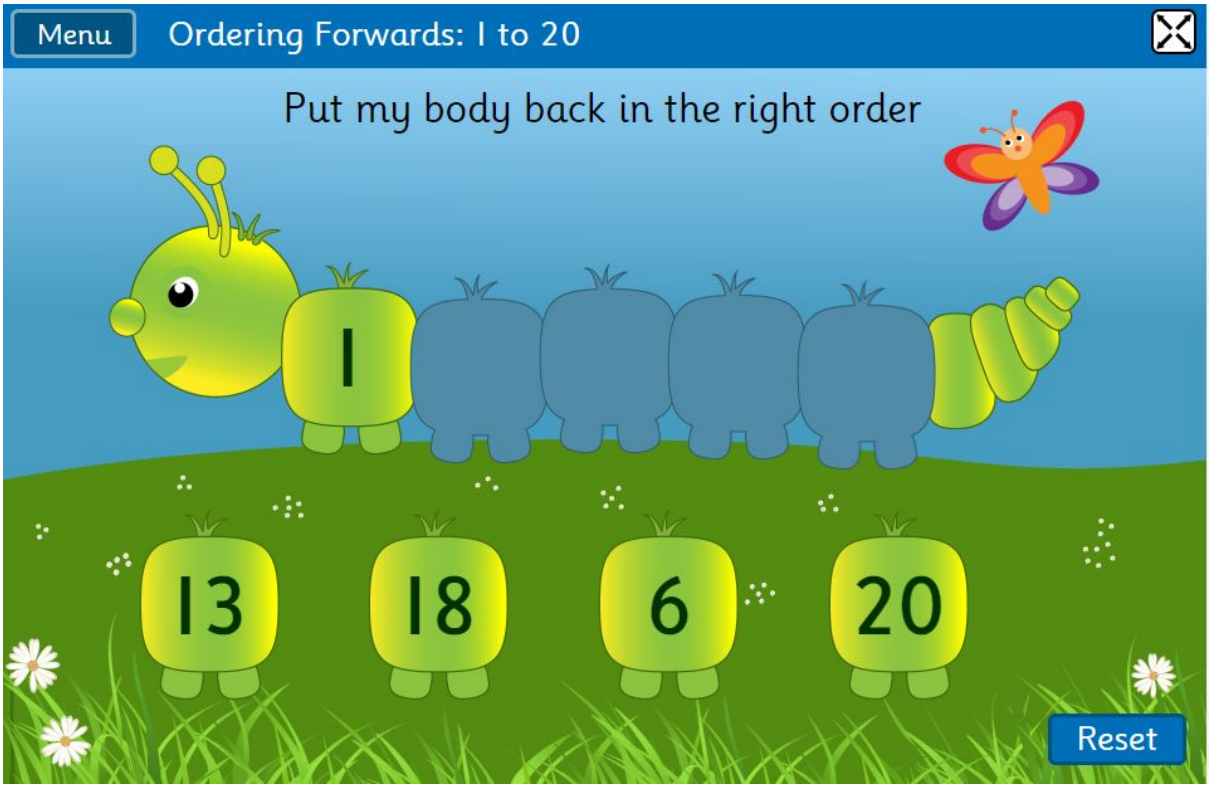

Can you order the numbers on the caterpillar?

The numbers get bigger as the go along